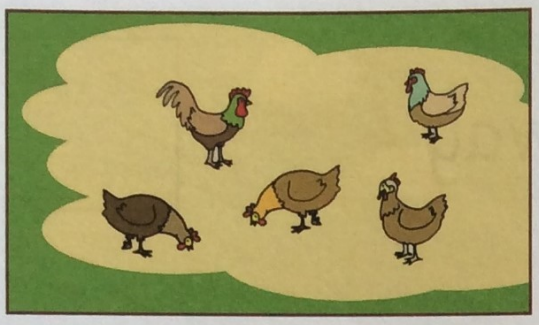

Cross out the chickens. Do the subtraction.

5 take away 3.

5 – 3 = ☐

4 – 1 = ☐

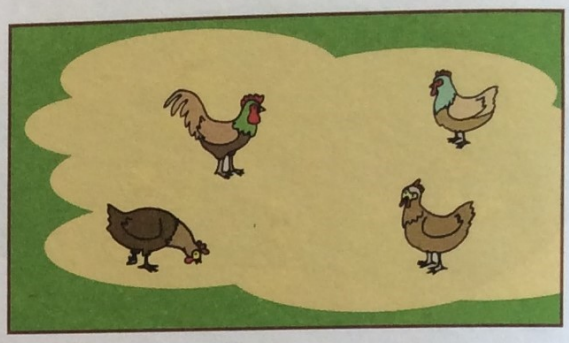

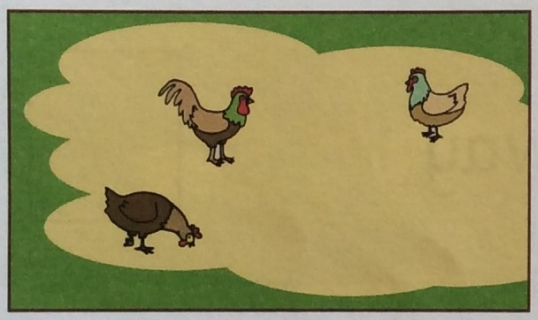

3 – 2 = ☐

2 – 0 = ☐

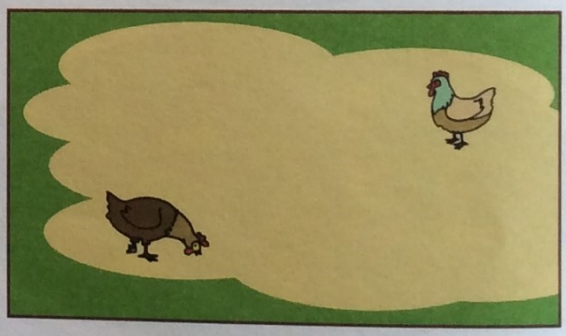

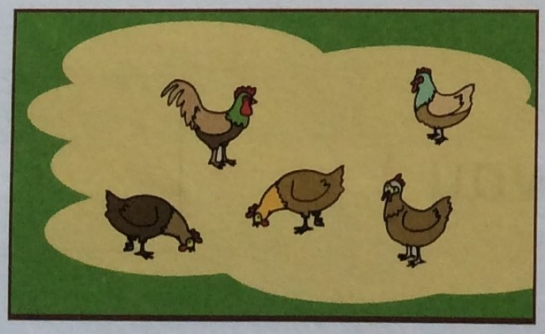

5 – 2 = ☐

4 – 3 = ☐

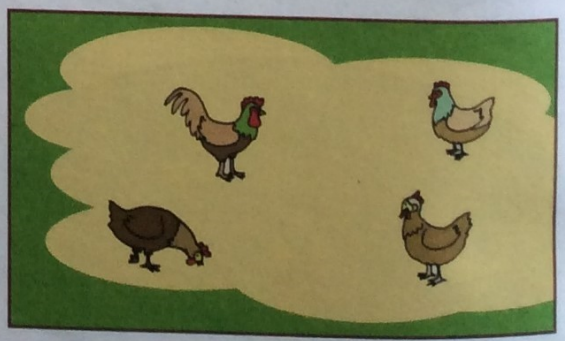